Chapter 14 Number Facts

Lesson 1 Number Facts to 10

Count, write, and circle.

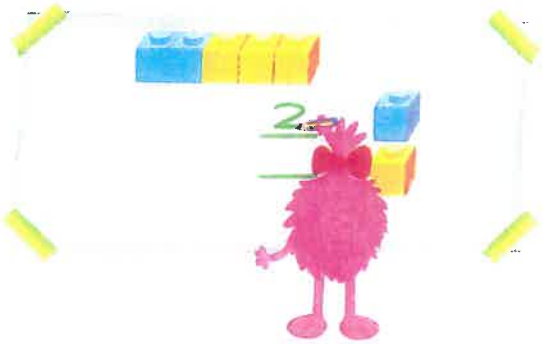

1

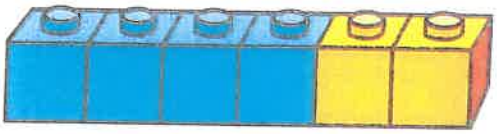

There are _____ 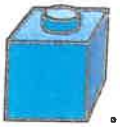 .

There are _____ 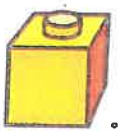 .

How many in all? 2 4 6

2

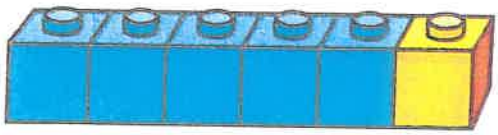

There are _____ 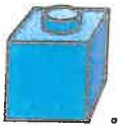 .

There are _____ 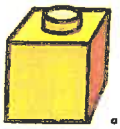 .

How many in all? 3 6 7

3

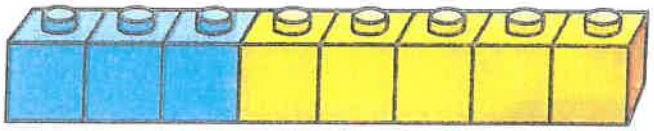

There are _____ 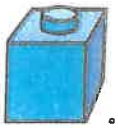 .

There are _____ 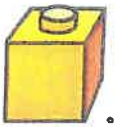 .

How many in all? 8 9 10

4

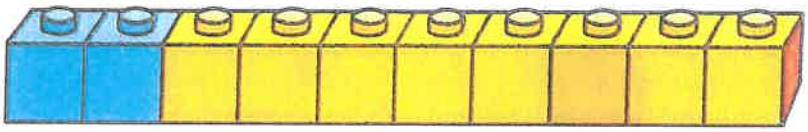

There are _____ 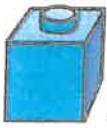 .

There are _____ 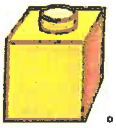 .

How many in all? 7 8 10

5

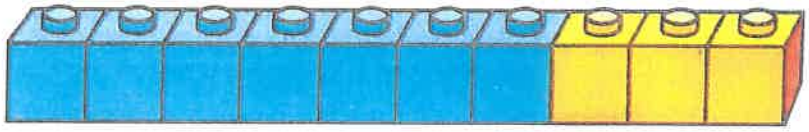

There are _____ 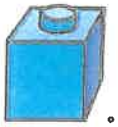 .

There are _____ 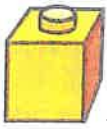 .

How many in all? 10 11 12

Color, count, and write.
Write the number sentence.

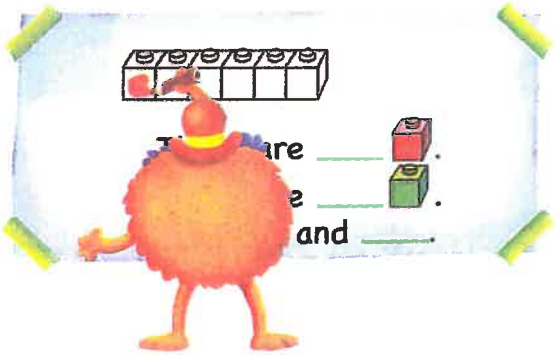

1

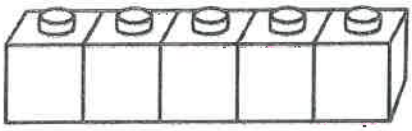

There are _____ 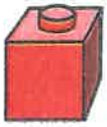 .

There are _____ 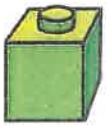 .

5 is _____ and _____ .

2

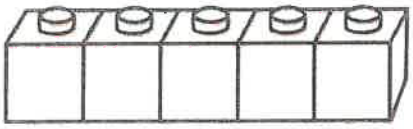

There are _____ 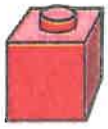 .

There are _____ 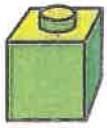 .

5 is _____ and _____ .

3

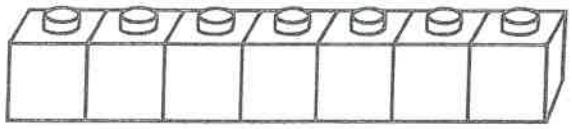

There are _____ 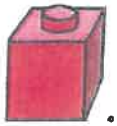 .

There are _____ 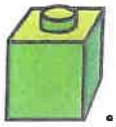 .

7 is _____ and _____ .

4

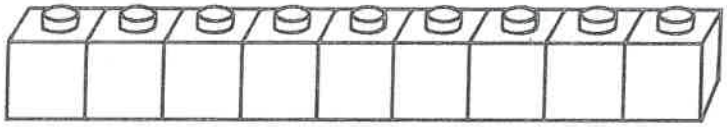

There are _____ 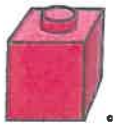 .

There are _____ 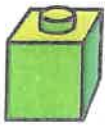 .

9 is _____ and _____ .

5

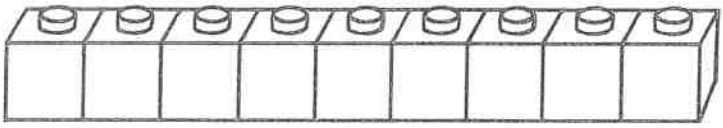

There are _____ 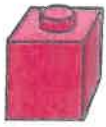 .

There are _____ 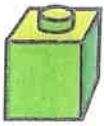 .

9 is _____ and _____ .

Lesson 2 **Combining Sets**

Count and write.

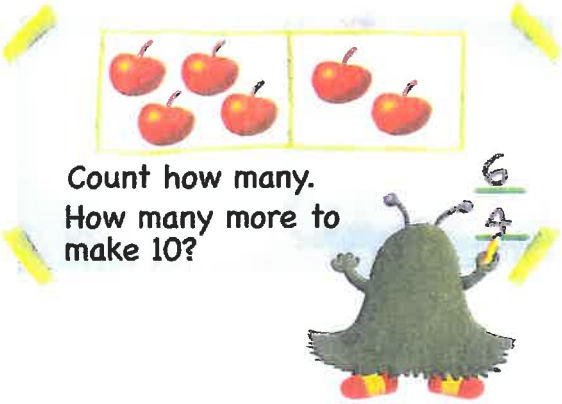

1

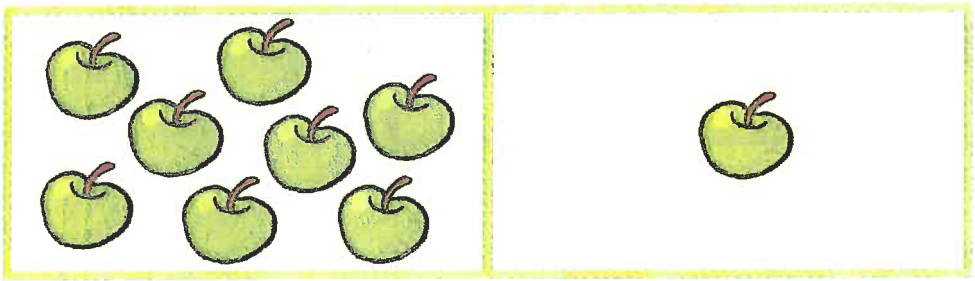

Count how many. _____

How many more to make 10? _____

2

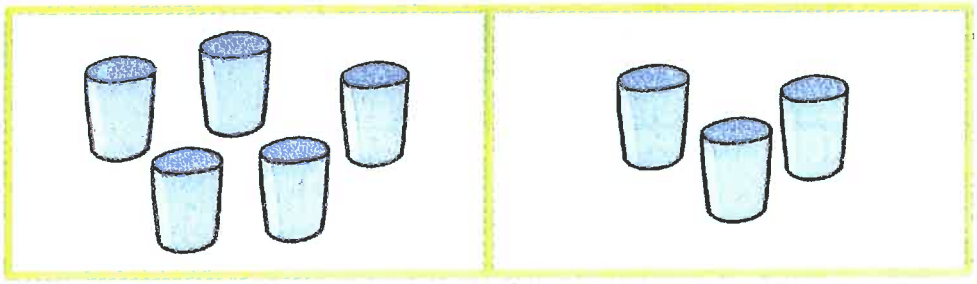

Count how many. _____

How many more to make 10? _____

3

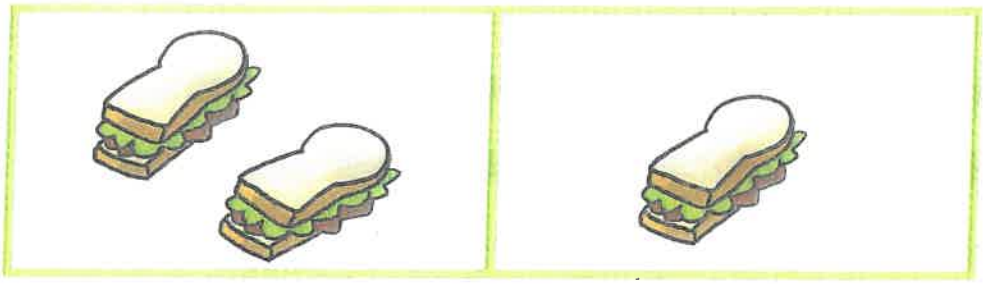

Count how many. _____

How many more to make 10? _____

4

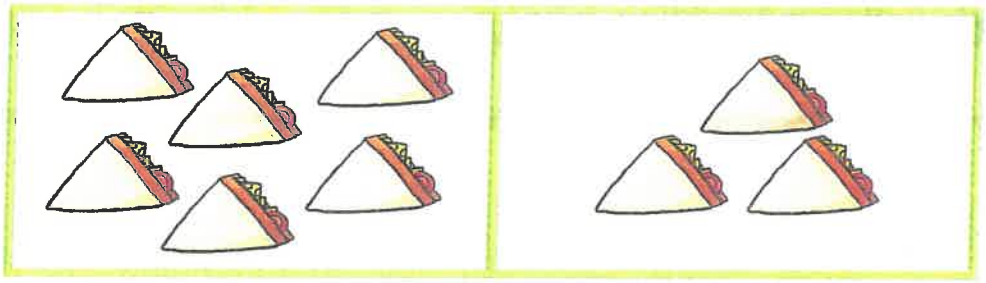

Count how many. _____

How many more to make 10? _____

5

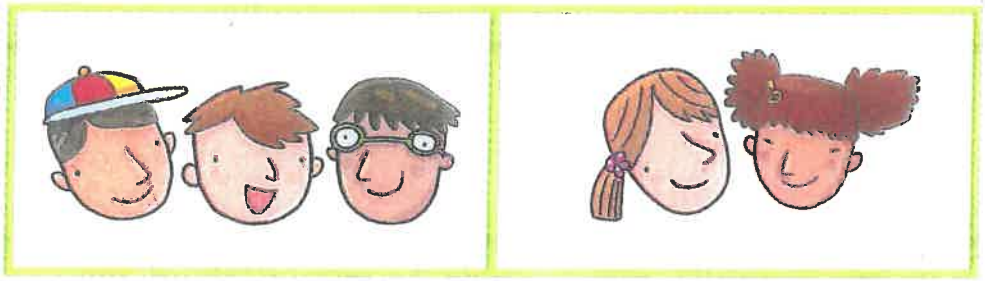

Count how many. _____

How many more to make 10? _____

Lesson 3 Composing and Decomposing Numbers to 20

Count and write. Write the number sentence.

1

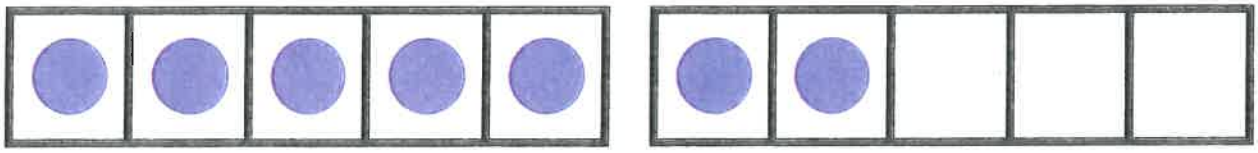

5 and 2 make ____ .

2

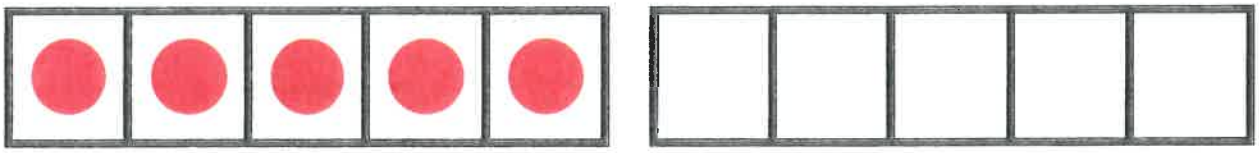

____ and ____ make ____ .

3

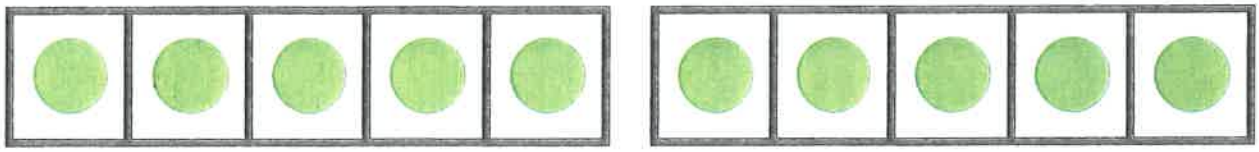

____ and ____ make ____ .

4

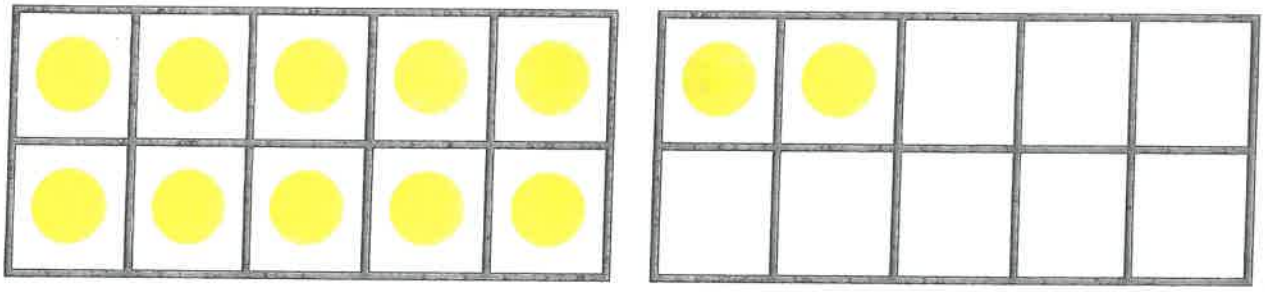

_____ and _____ make _____ .

5

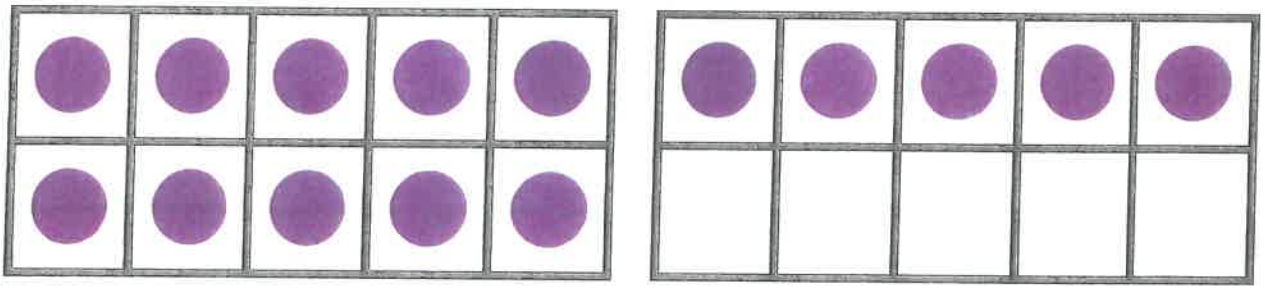

_____ and _____ make _____ .

6

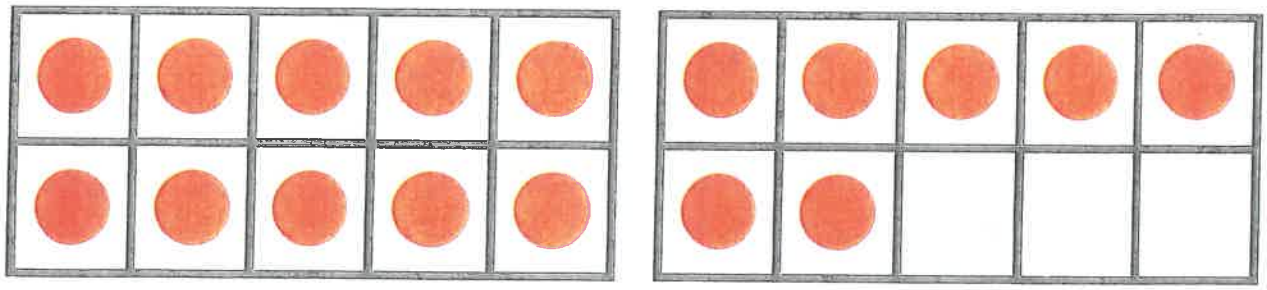

_____ and _____ make _____ .

Draw ◯. Write the number sentence.

1

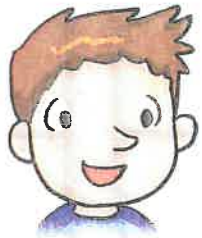

7

7 is _____ and _____ .

2

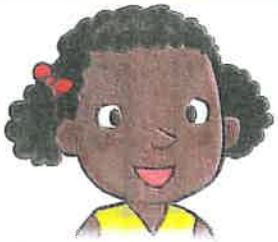

9

_____ is _____ and _____ .

3

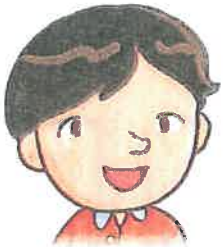

5

_____ is _____ and _____ .

4

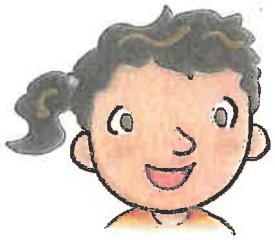

16

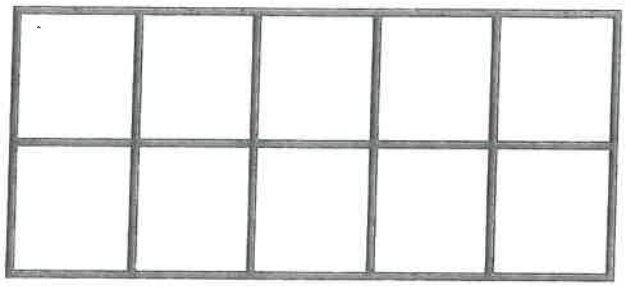

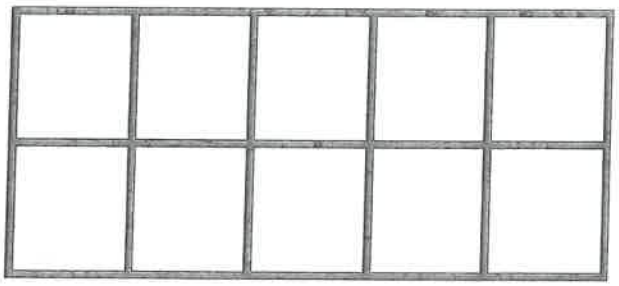

_____ is _____ and _____ .

5

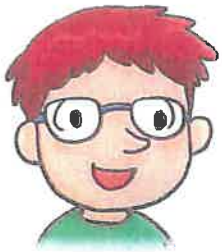

14

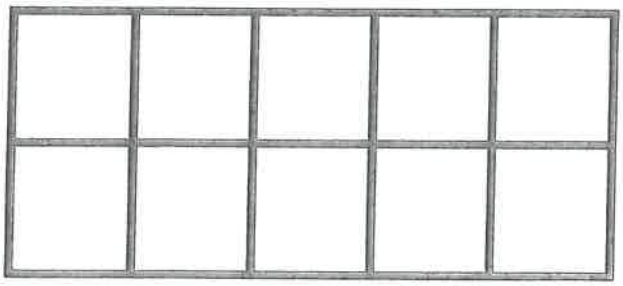

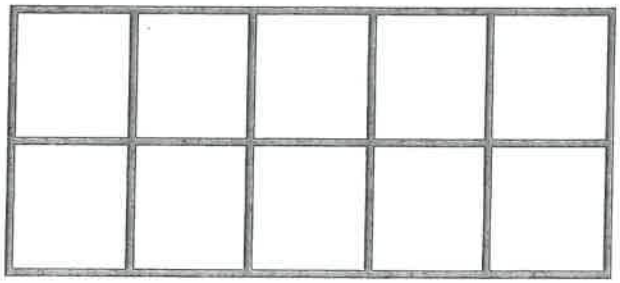

_____ is _____ and _____ .

Lesson 4 **Counting On**

Count and write.

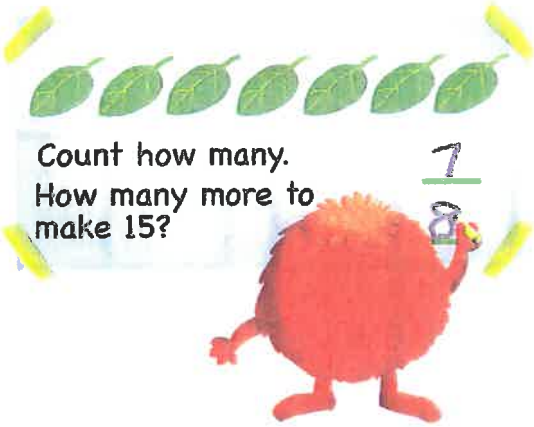

1

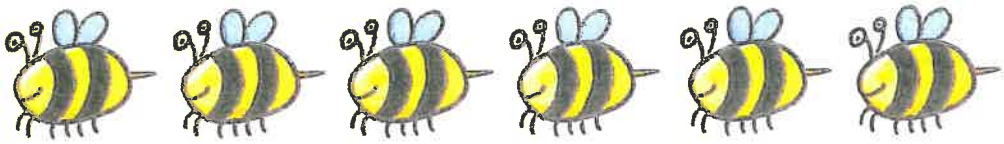

Count how many. _____

How many more to make 15? _____

2

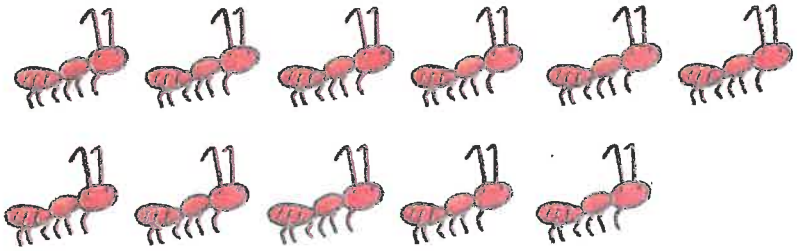

Count how many. _____

How many more to make 15? _____

3

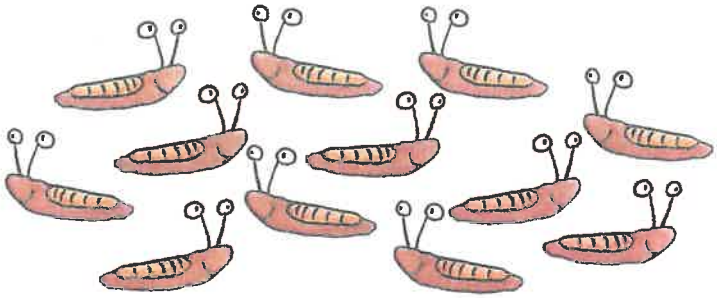

Count how many. _____

How many more to make 15? _____

4

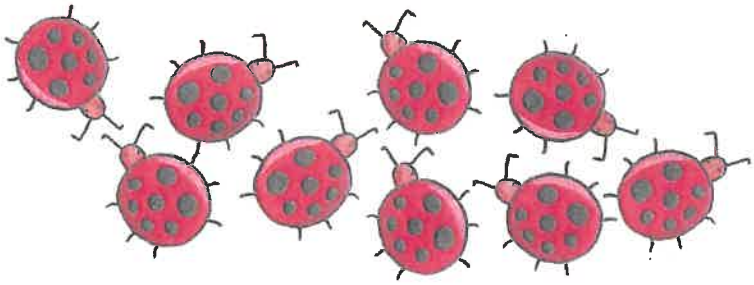

Count how many. _____

How many more to make 15? _____

5

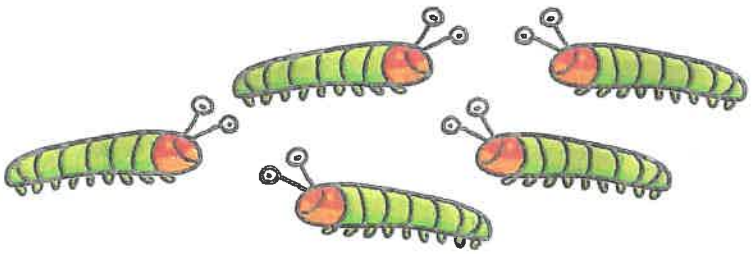

Count how many. _____

How many more to make 15? _____

Count and write.

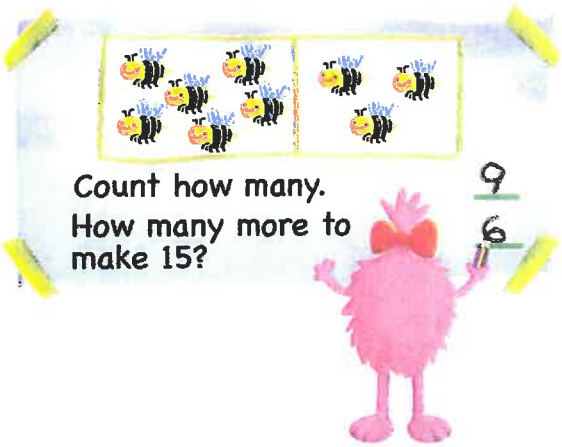

1

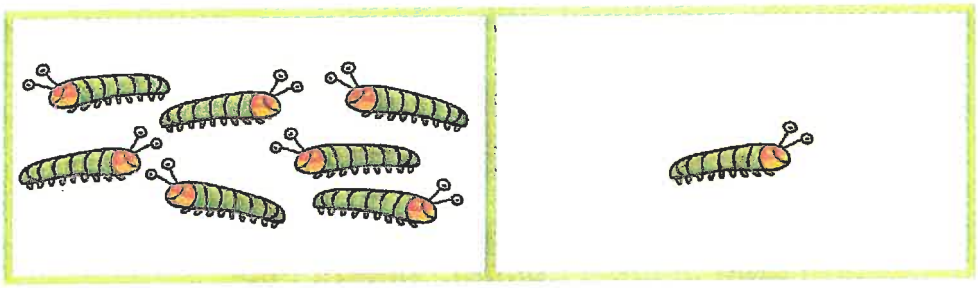

Count how many. _____

How many more to make 15? _____

2

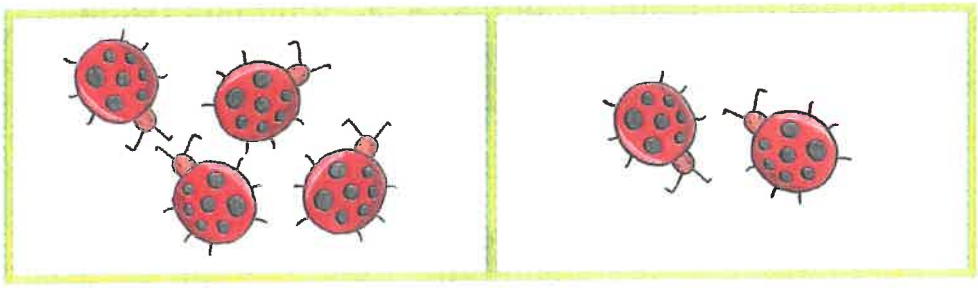

Count how many. _____

How many more to make 15? _____

3

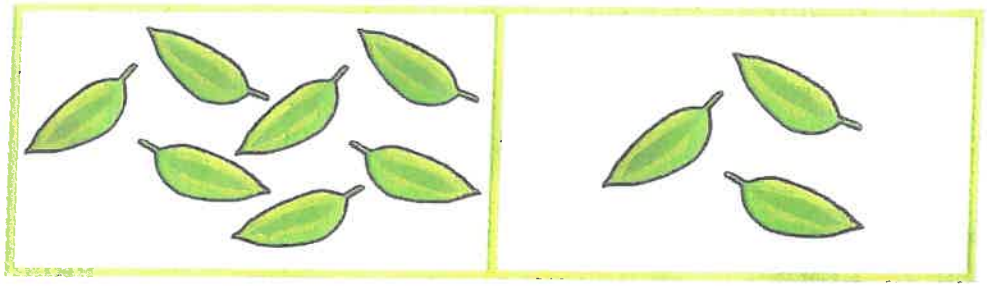

Count how many. _____

How many more to make 15? _____

4

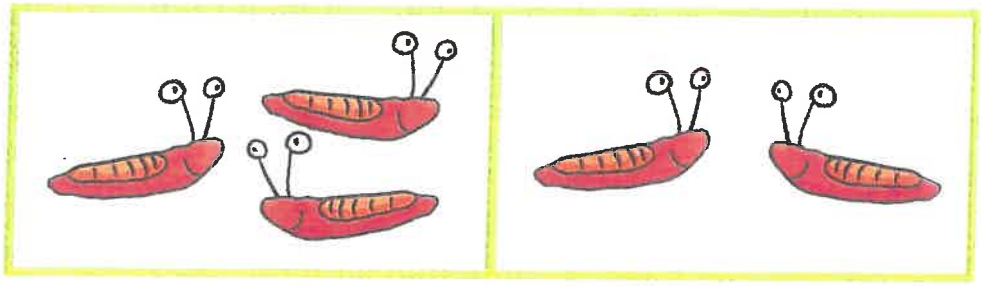

Count how many. _____

How many more to make 15? _____

5

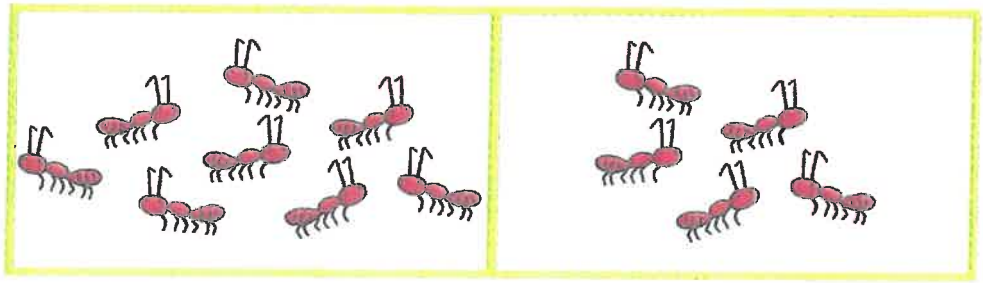

Count how many. _____

How many more to make 15? _____

Workmat 1

WORK MAT

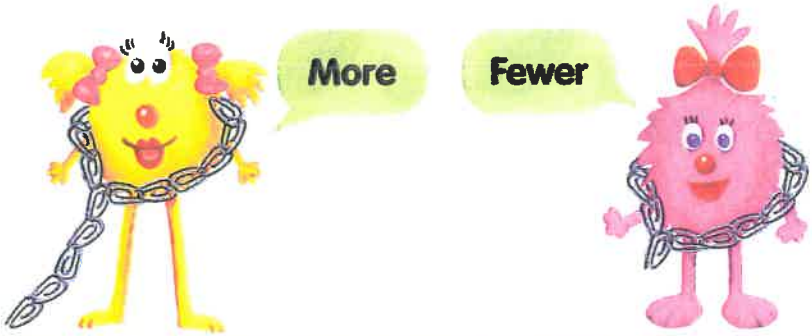